Mathematics

Comparing and classifying isosceles and scalene triangles

Miss Darwish

Independent task

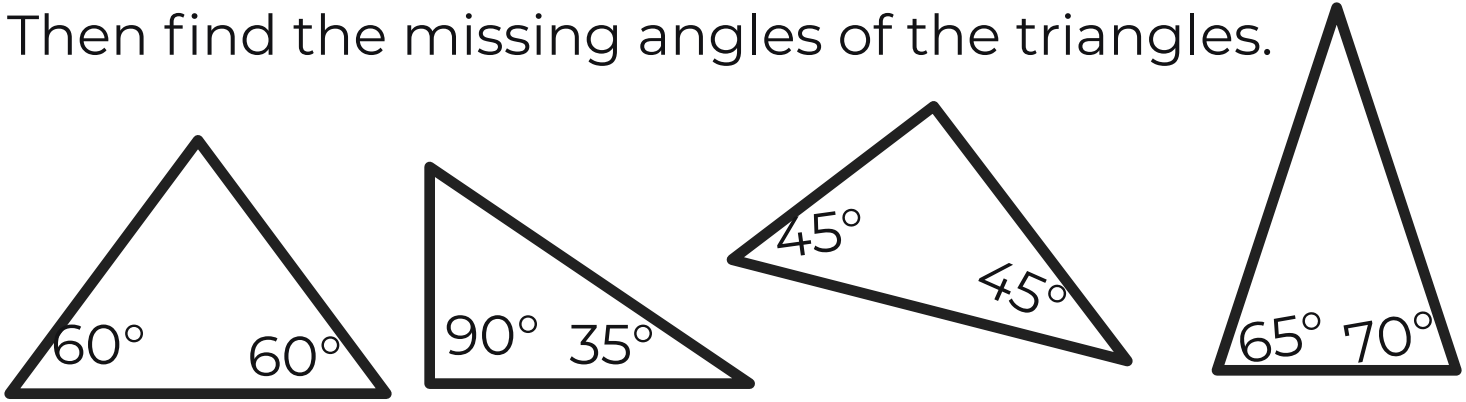

Write the name of each triangle.

Then find the missing angles of the triangles.

Not drawn to scale.