Mathematics
Lesson 2 of 15

Unit 6: Fractions and Decimals

Representing fractions

Independent Task

Mr Whitehead

Find the length of the rods

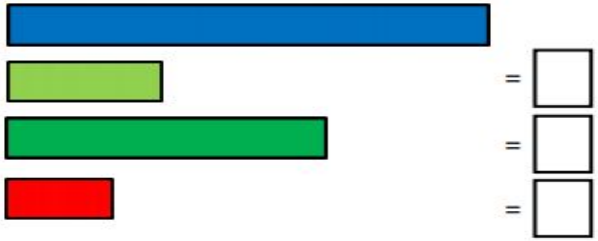

If the blue rod has a length of 1...

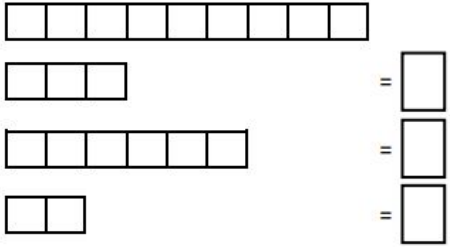

If the rod has a length of 1...

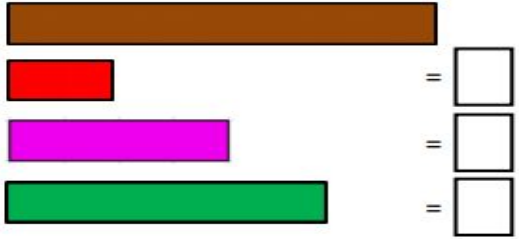

If the brown rod has a length of 1...

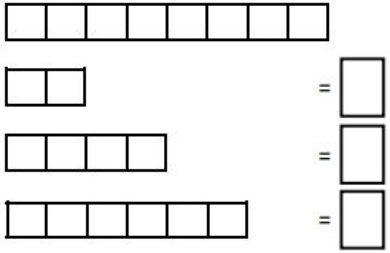

If the rod has a length of 1...

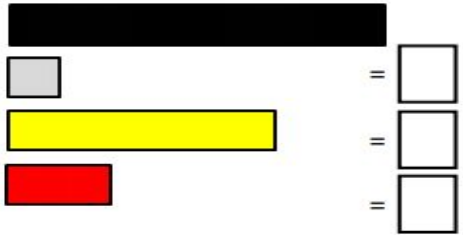

If the black rod has a length of 1...

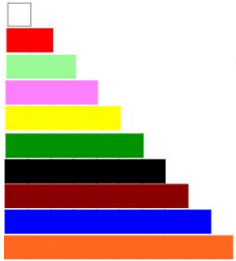

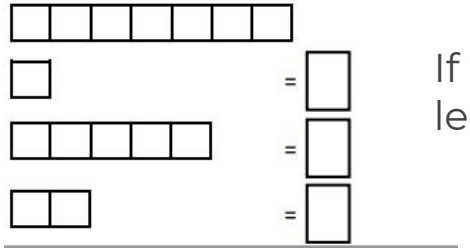

If the rod has a length of 1...