Maths

Year 3

# Angles and Shape:
# To recognise right angles

## Main Independent Activity

Miss Brinkworth

## Part A Decide which of these shapes have rights angles

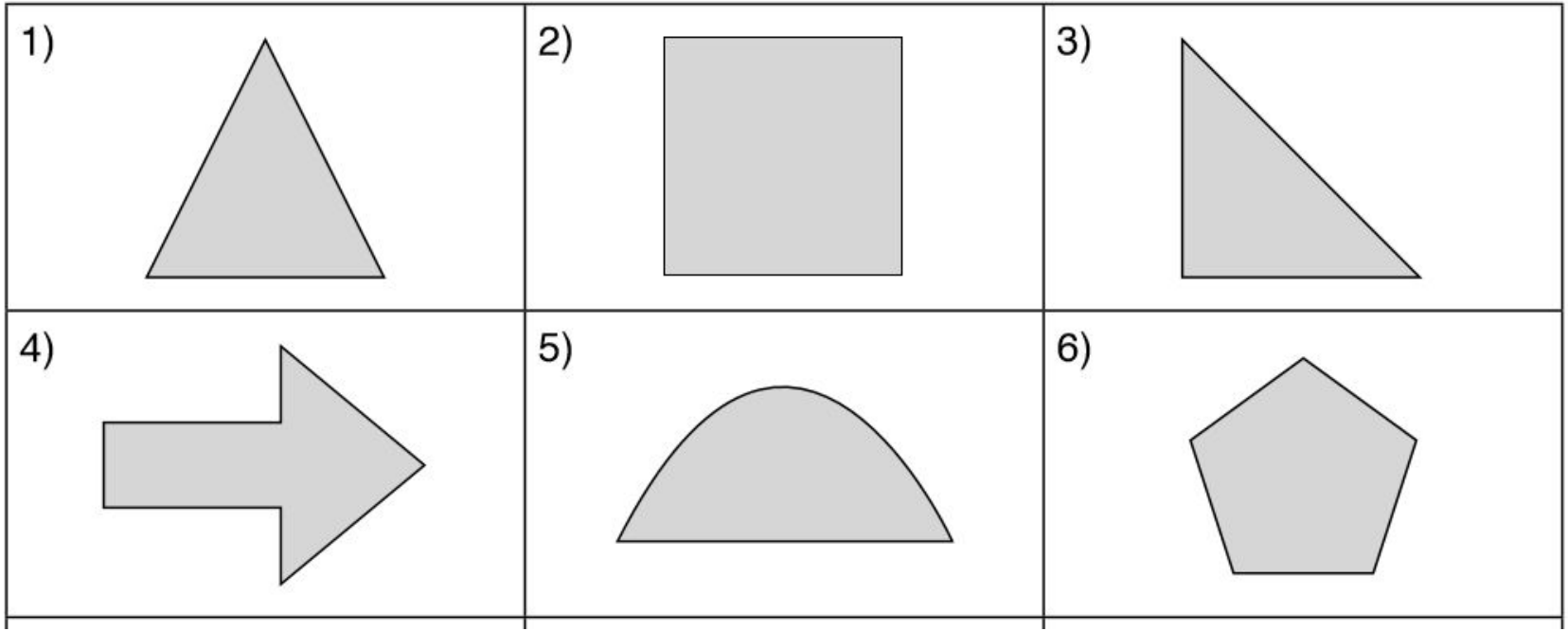


**<u>Challenge</u> - Which do you think has the most right angles?**

## Part B

1.

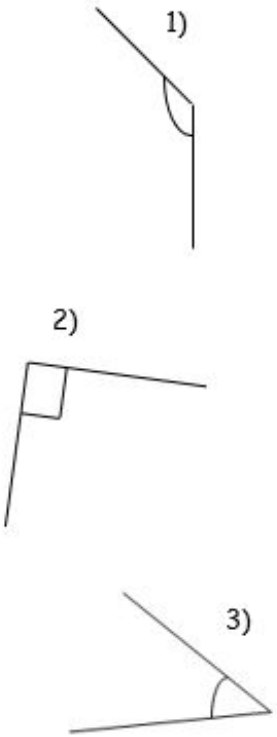

Find the right angle below

2.

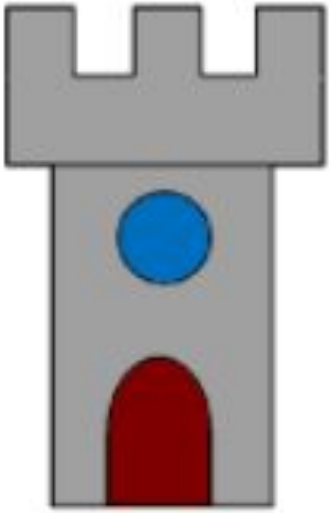

Circle all the right angles in this picture

<u>Challenge</u> - Draw shapes that have 1, 2, and 4 right angles